Money Grids (2)

Name _____

Find the total of all the rows and columns.

1.

	5	1	1	10
	10	5	5	50
	1	1	1	20
	1	50	10	1

2.

	10	20	50	10
	50	50	1	50
	5	50	10	1
	2	1	1	5

3.

	2	5	1	1
	10	20	20	10
	20	1	20	20
	1	5	1	5

4.

	1	1	10	50
	20	1	20	20
	10	20	2	5
	20	10	20	5

5.

	10	1	20	2
	50	10	5	20
	1	50	50	1
	50	20	5	5

6.

	10	5	5	2
	50	50	10	50
	50	1	2	1
	2	50	2	20