Money Grids (1)

Name _____

Find the total of all the rows and columns.

1.

	1	2	1
	5	2	2
	5	5	2

2.

	5	5	1
	2	2	1
	2	2	2

3.

	1	1	2
	2	2	1
	5	5	1

4.

	5	2	2
	5	1	5
	5	1	1

5.

	1	5	2
	1	2	5
	2	1	2

6.

	1	5	1
	5	5	2
	5	1	5