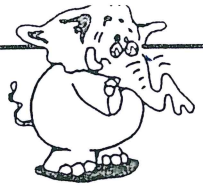

Test 19

1.

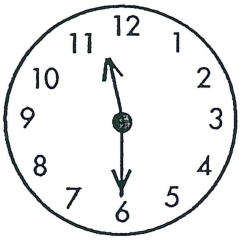

$\frac{1}{2}$ past ☐

2.

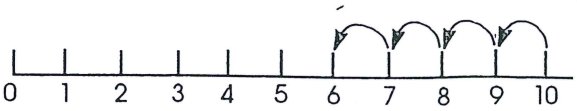

10 – 4 = ☐

3.

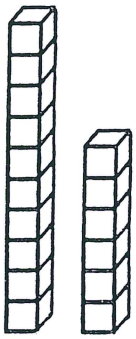

How many cubes?

☐

4.

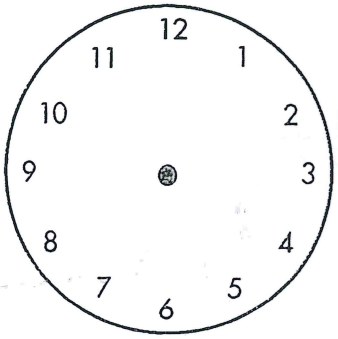

Draw 5 o'clock.

5. Fill in the missing numbers.

2, 4, ☐, ☐, 10, 12

6.

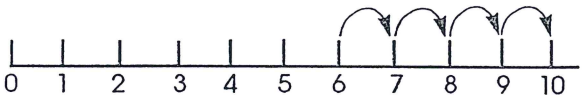

6 + ☐ = 10

7.

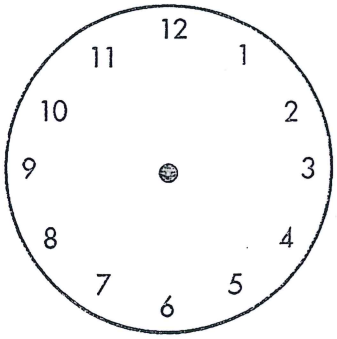

Draw 8 o'clock.

8.

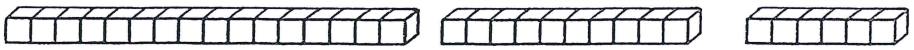

16 = 10 + ☐

9.

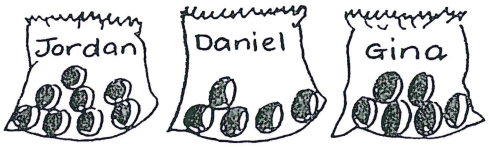

Who has the least?

☐

10.

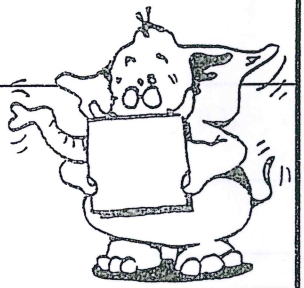

Who has the most?

☐

© Folens (copiable page)