Sally

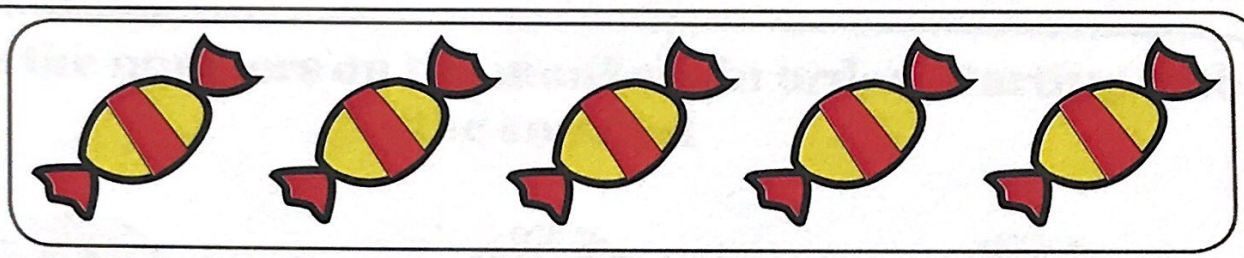

Anya

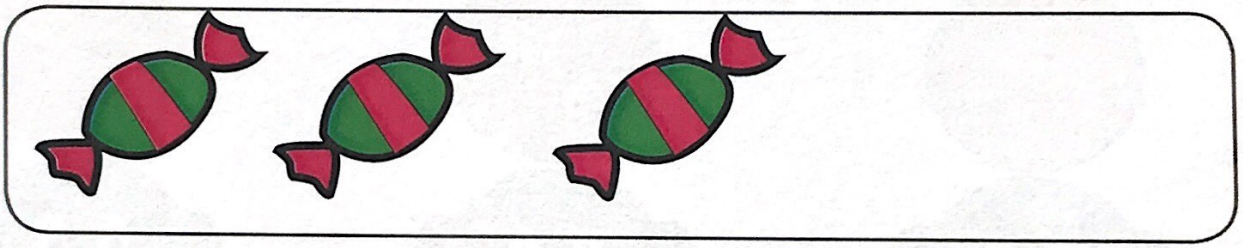

Zara

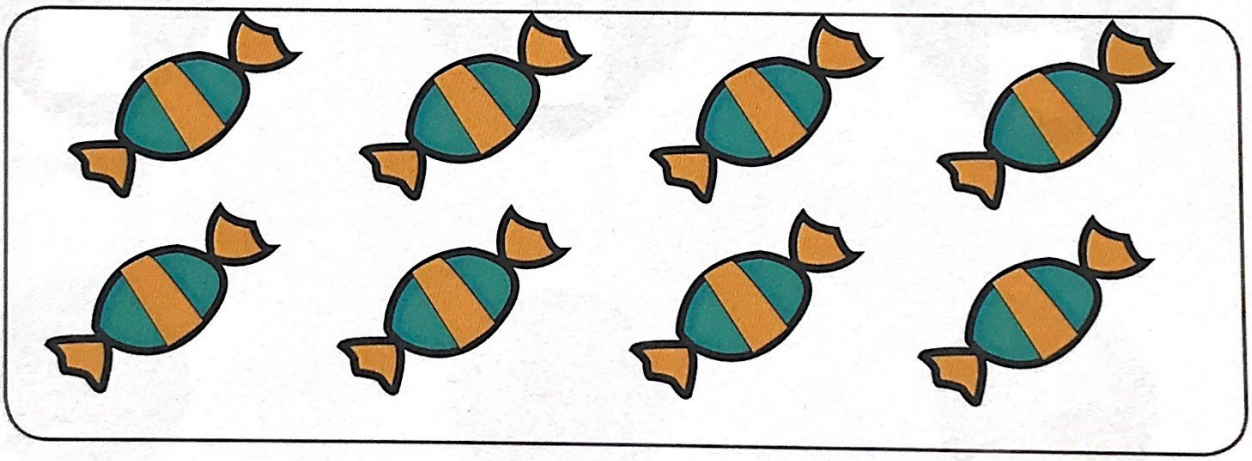

41) Who has the most sweets?

42) Who has the least sweets?

43) Which is more? Circle the answer

24p or 18p