On the right track

1 Dan spotted these footprints on the trail.
Find the approximate area of each.

(a)

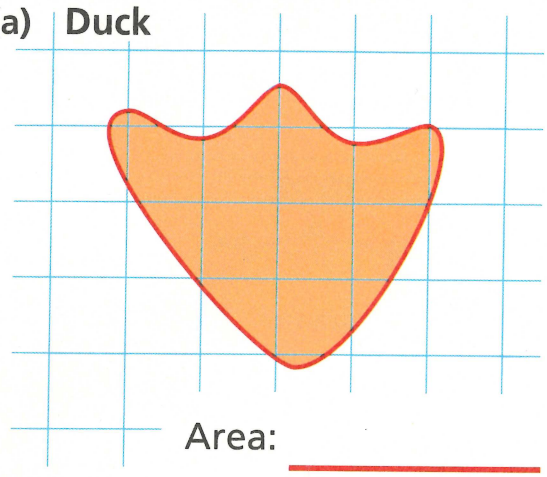

Duck

Area: _____

(b)

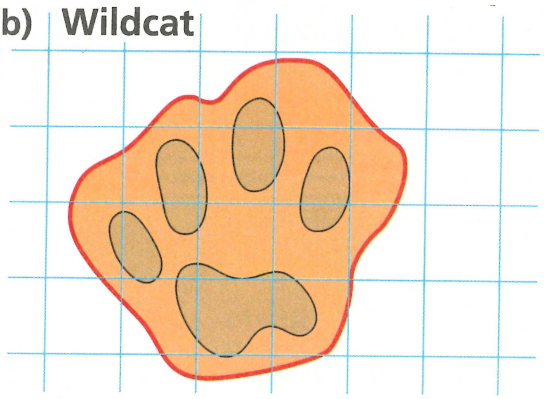

Wildcat

Area: _____

2 Draw 2 animal or bird footprints. Write the area of each.

3

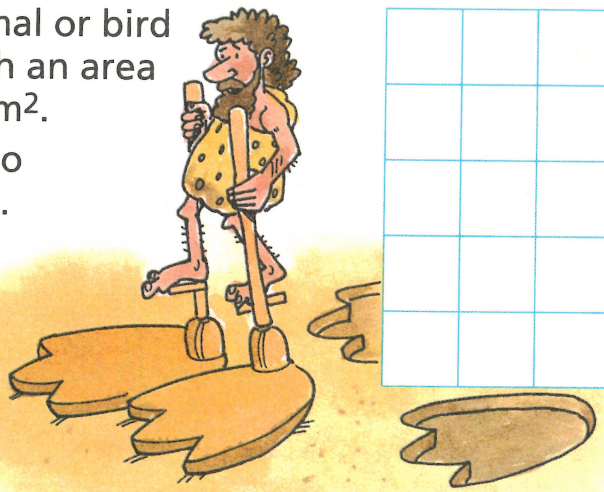

(a) Draw an animal or bird footprint with an area of about 20 cm².

(b) Ask a friend to check its area.

4 Draw your own footprint on centimetre squared paper.
Find the approximate area of your footprint.

Area: _____

Ask your teacher what to do next.