Activity / Topic Title

Activity Sheet

Name: _____ Class: _____

Draw the reflection of each of these shapes in the mirror line.

1

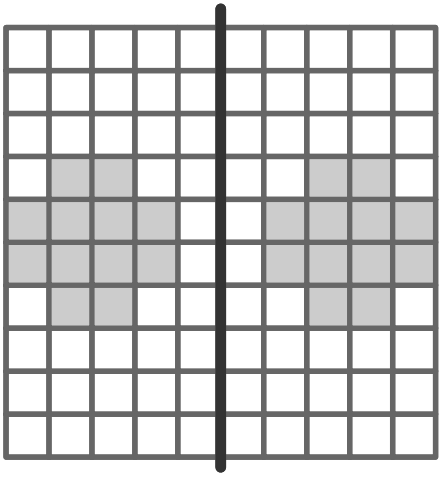

2

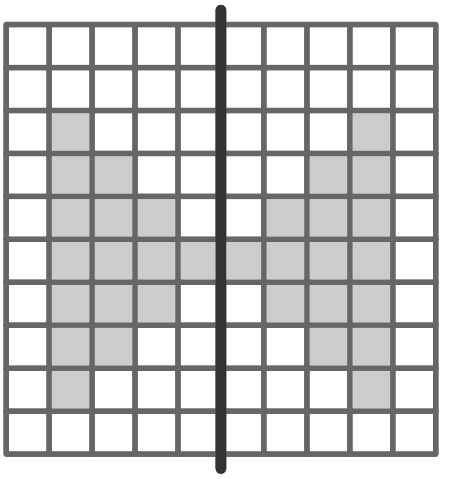

3

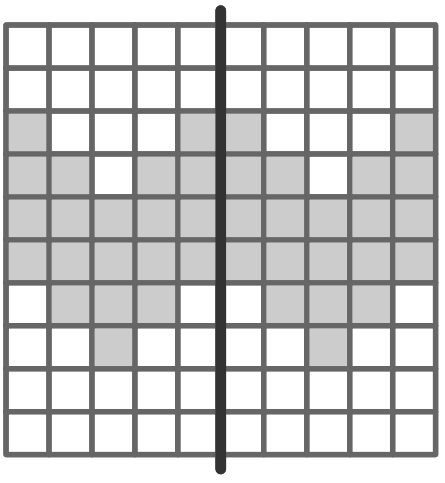

4

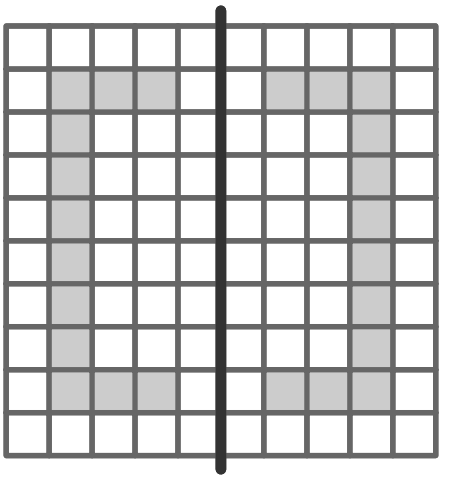

5

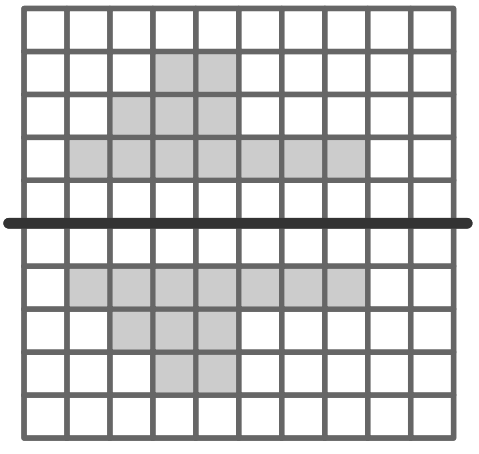

6

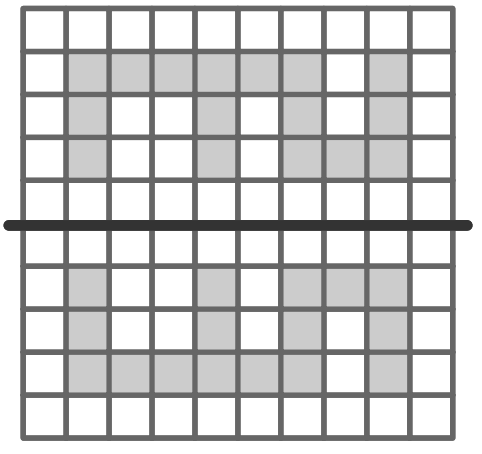

7

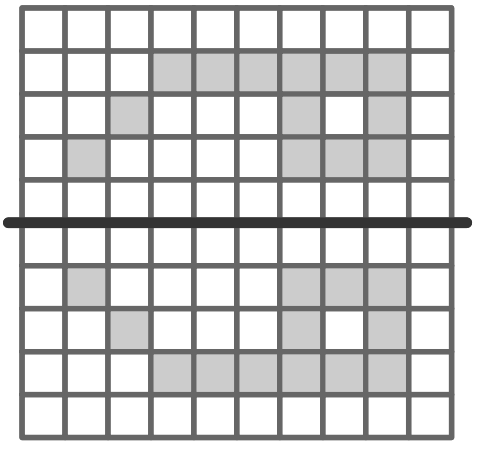

8

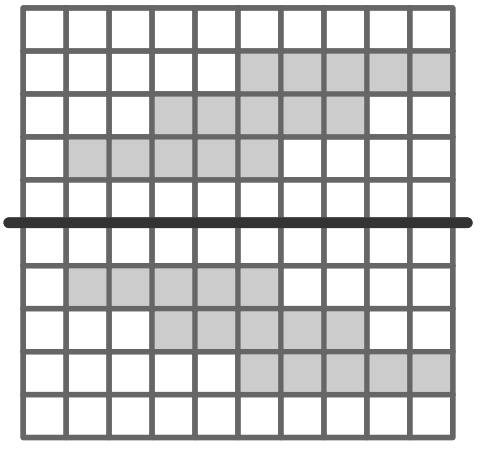

© EducationCity.com

This may be reproduced for class use within current subscriber institutions.

Relax and Reflect

Activity Sheet

Name: _____ Class: _____

Choose four shapes of your own. Draw the shapes and reflections in the grids.

9

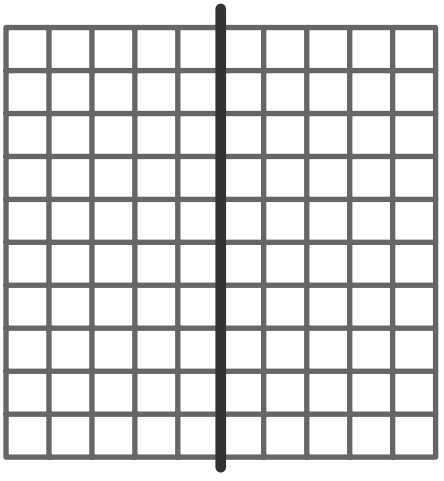

10

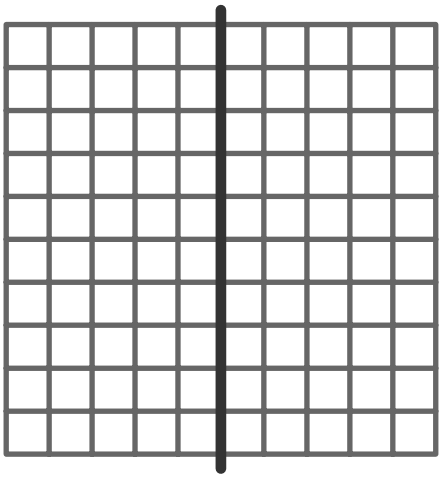

11

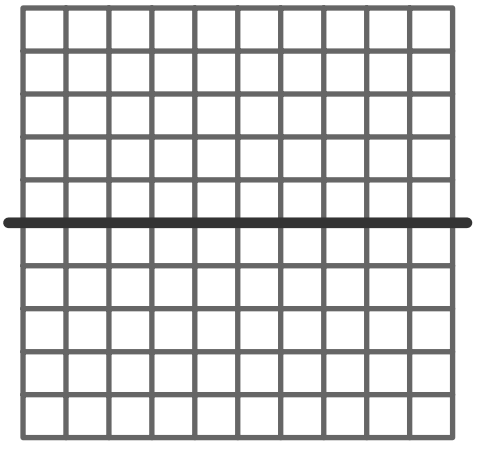

12

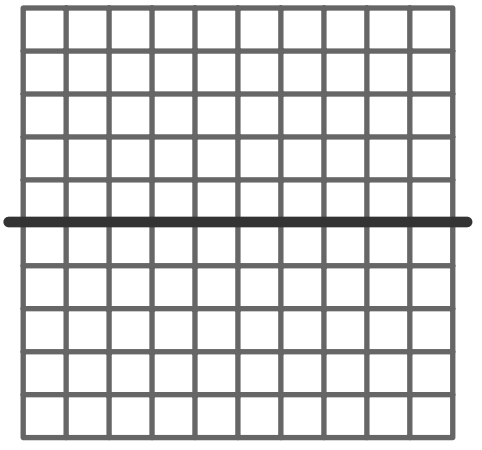

Accept all reasonable responses

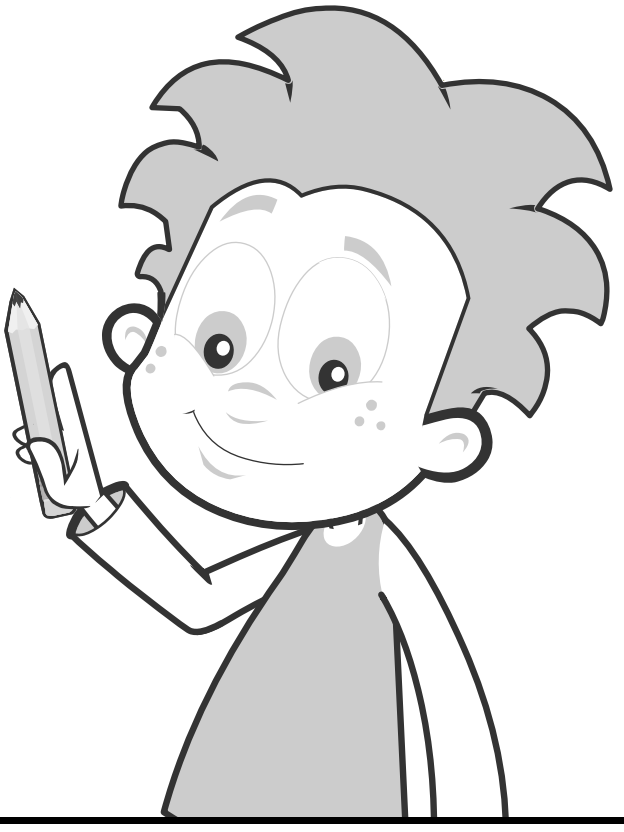

© EducationCity.com

This may be reproduced for class use within current subscriber institutions.