Feeds

1 Complete each scale by writing a volume beside each mark.

(a)

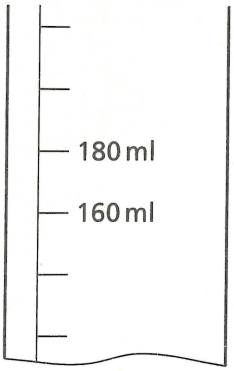

(b)

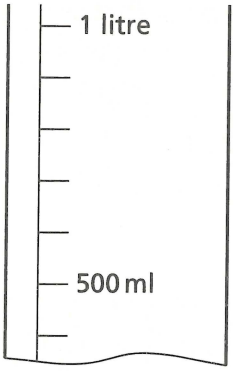

(c)

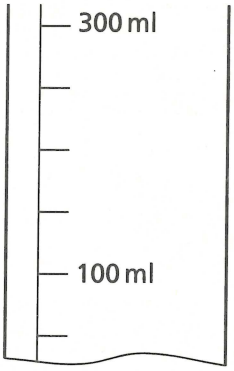

2 Colour the volumes of these ingredients on the scales in question **1**.

(a) broth: 140 ml (b) plant juice: 800 ml (c) milk: $\frac{1}{4}$ l

3

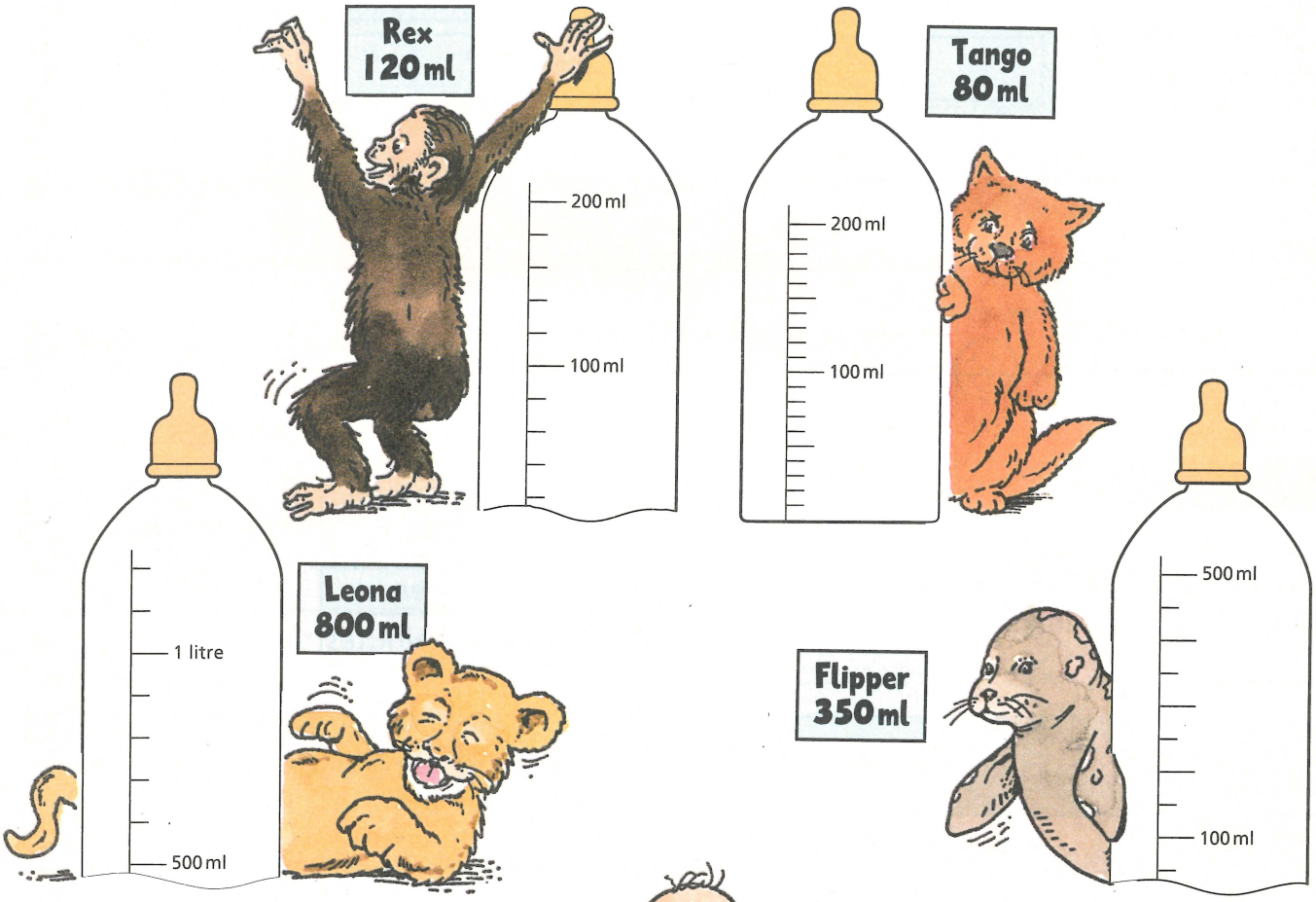

Colour the bottles to show the volume in each baby's feed.

4

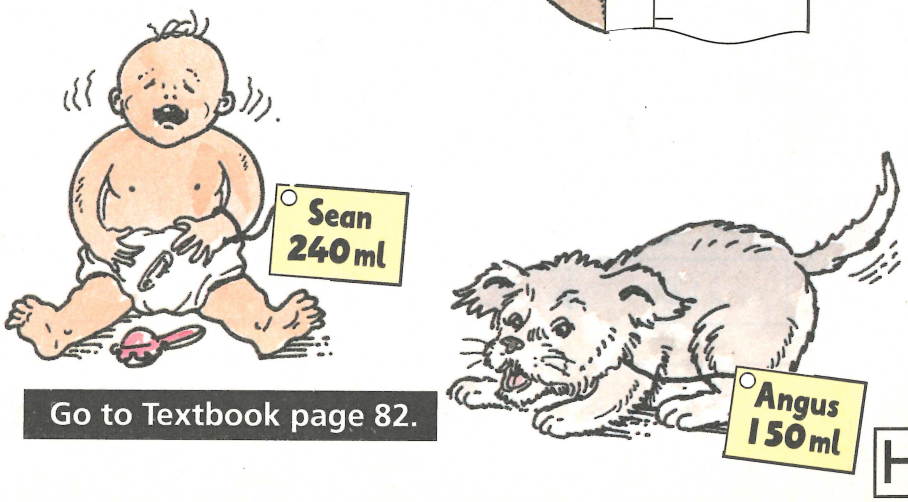

Use measuring jars and water to measure out feeds for these two babies:

Go to Textbook page 82.