Direction

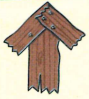

is north. Write the direction of the arrows.

1. north

1 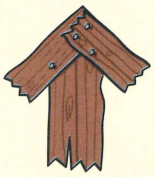

2 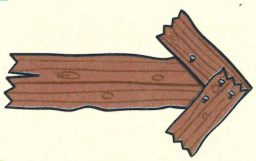

3 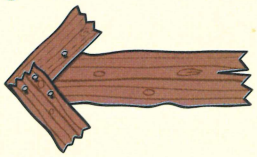

4 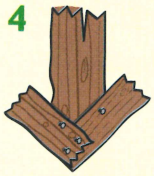

5 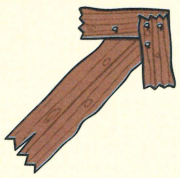

6 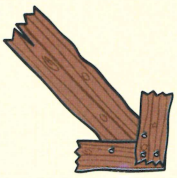

7 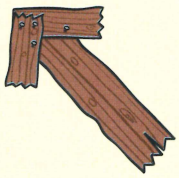

8 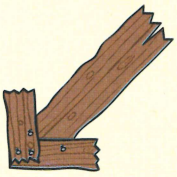

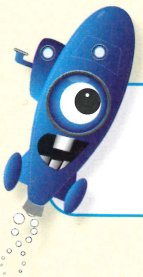

Write some pairs of directions that are opposite each other, e.g. north and south.

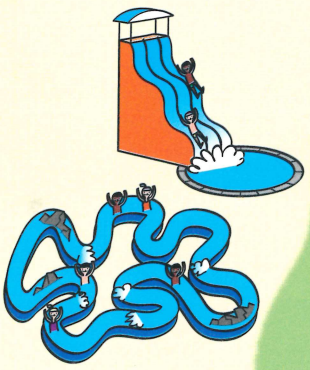

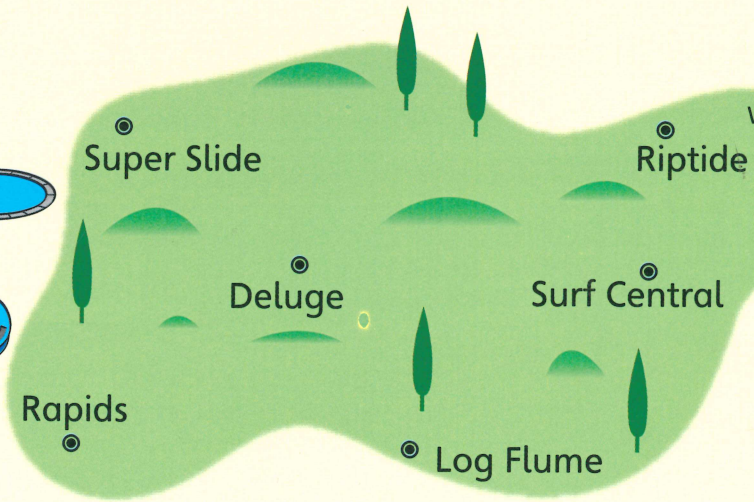

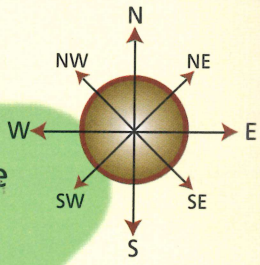

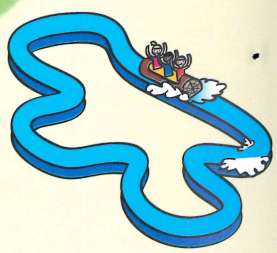

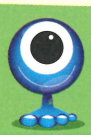

Where do you get to if you go:

9. Riptide

9 east from Super Slide?

10 south from Riptide?

11 west from Surf Central?

12 north from Rapids?

13 north-east from Log Flume?

14 south-west from Deluge?

I can make journeys involving compass directions

Direction

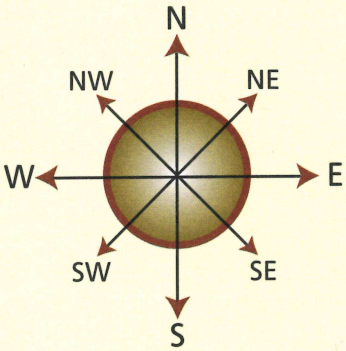

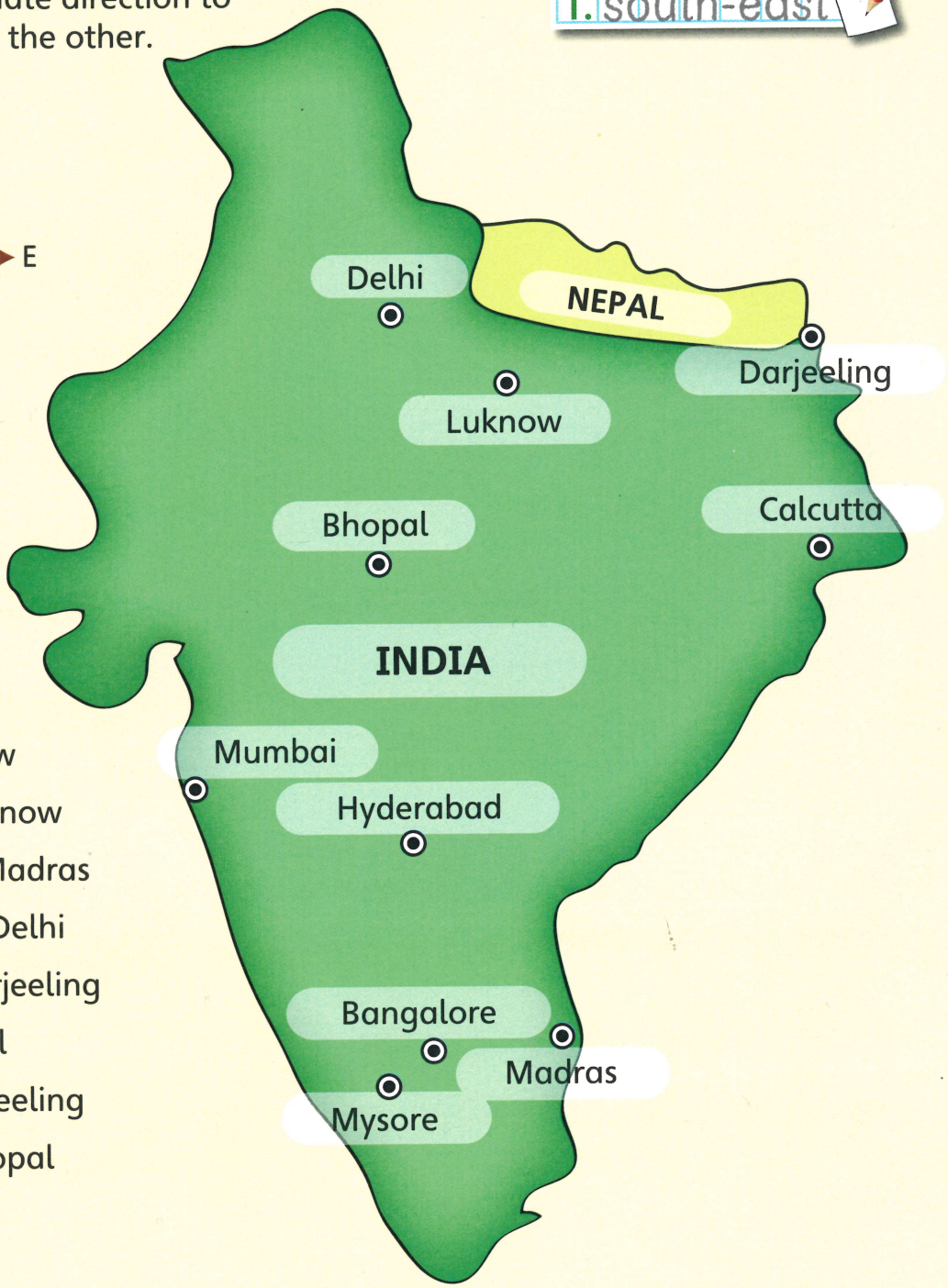

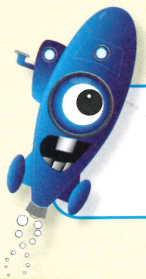

Write the approximate direction to go from one city to the other.

1. south-east

1 Delhi to Luknow
2 Mumbai to Luknow
3 Bangalore to Madras
4 Hyderabad to Delhi
5 Calcutta to Darjeeling
6 Delhi to Bhopal
7 Mysore to Darjeeling
8 Calcutta to Bhopal

Look for a map of India in an atlas.

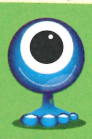

Write some direction questions of your own.

I can make journeys involving compass directions