Time Bandit

Activity Sheet

EducationCity.com

Name: _____ Class: _____

Look at the times on the 12-hour analogue clocks and write their matching time on the 24-hour digital clocks.

1 PM

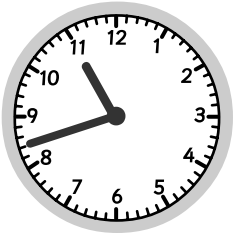

22 : 42

2 AM

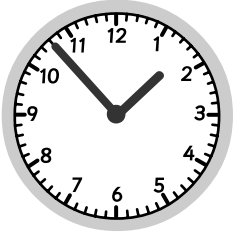

01 : 53

3 AM

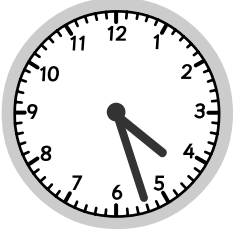

04 : 27

4 AM

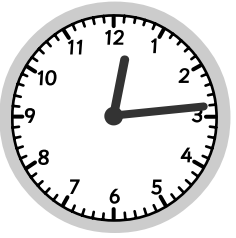

00 : 14

5 PM

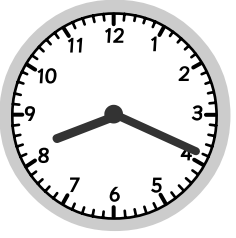

20 : 19

6 PM

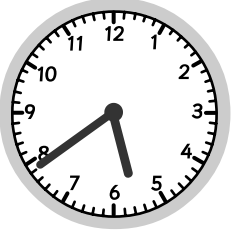

17 : 39

Look at the times on the 24-hour digital clocks and write their matching time on the 12-hour analogue clocks.

7 AM

09 : 13

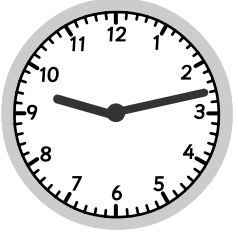

8 PM

15 : 55

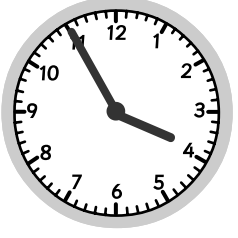

9 PM

18 : 11

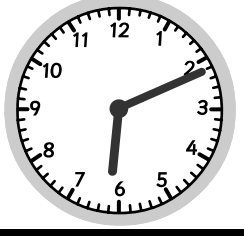

10 PM

14 : 54

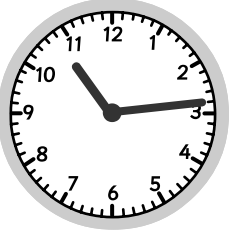

11 AM

06 : 35

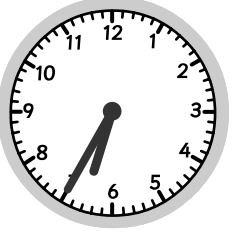

12 PM

12 : 22

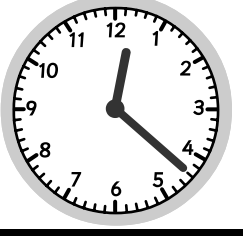

© EducationCity.com

This may be reproduced for class use within current subscriber institutions.