Name:

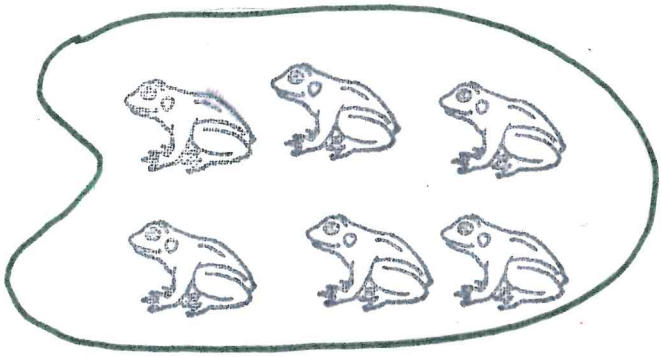

6 take away 1 =

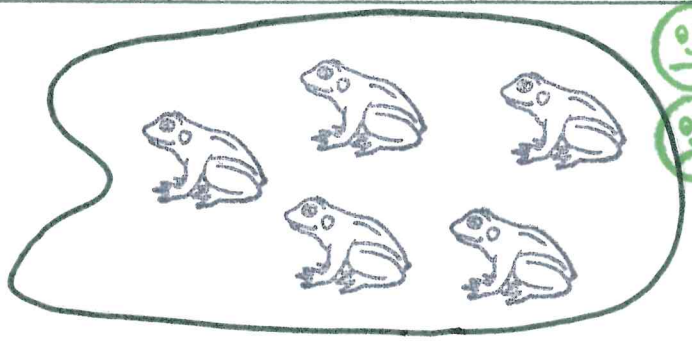

5 take away 2 =

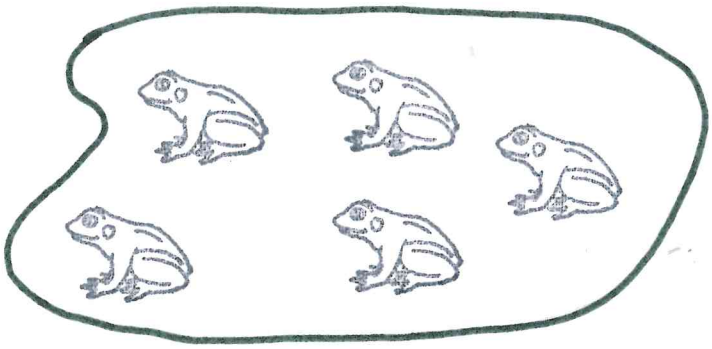

5 take away 3 =

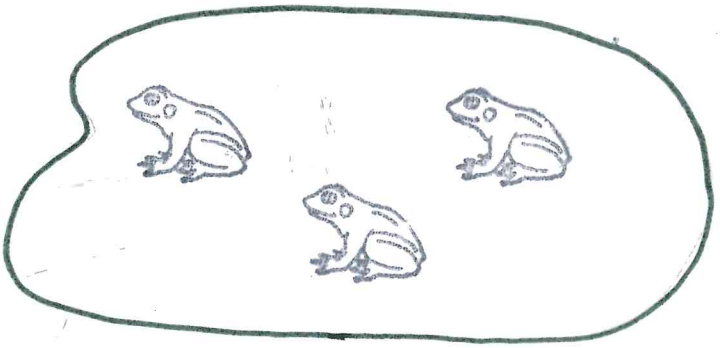

3 take away 2 =

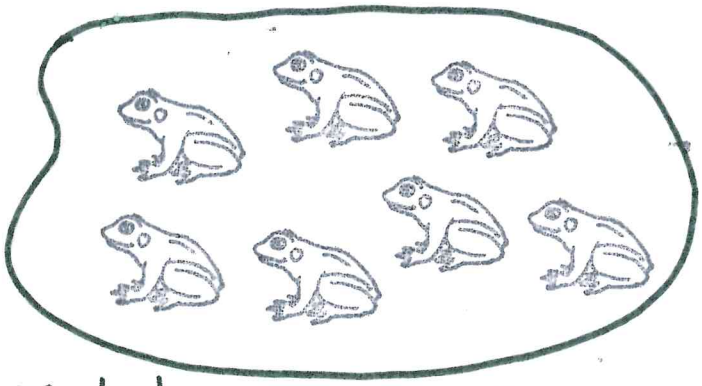

7 take away 3 =

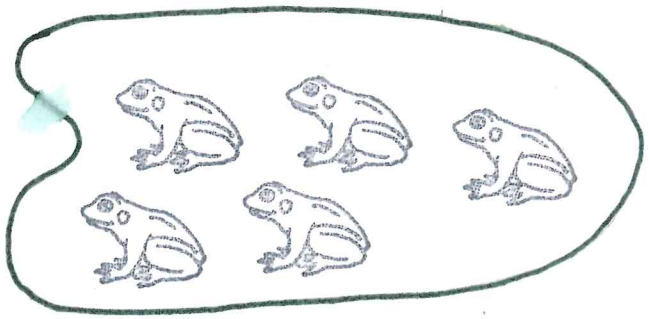

5 take away 4 =

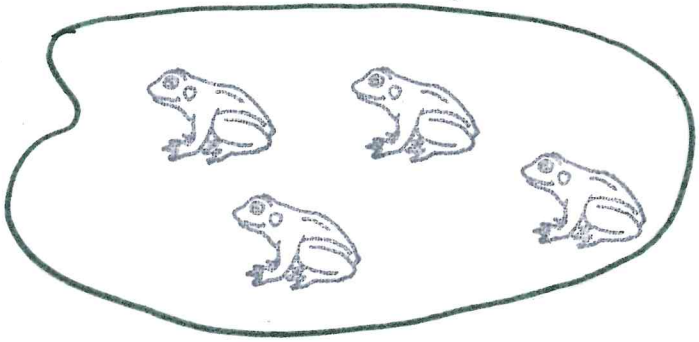

4 take away 0 =

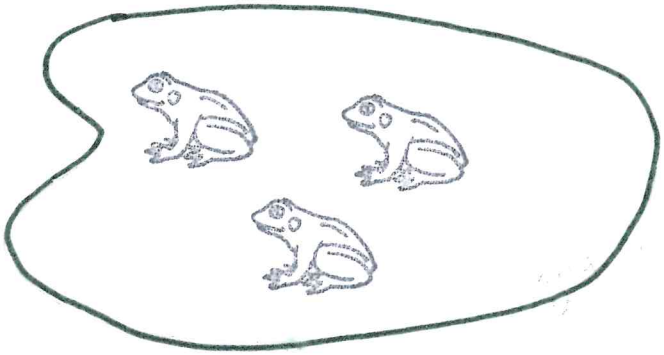

3 take away 3 =